Erstes Rechnen mit Brüchen

Bemale den angegebenen Bruchteil!

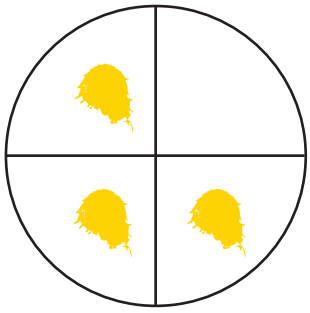

3/4

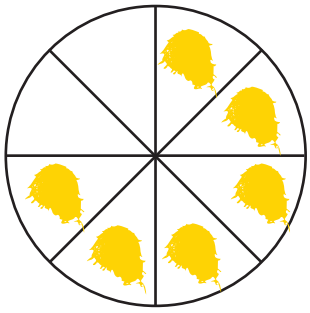

6/8

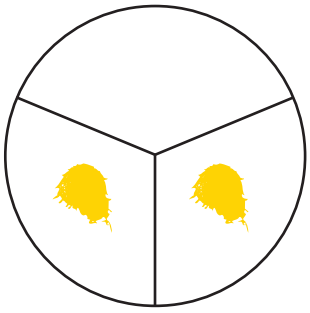

2/3

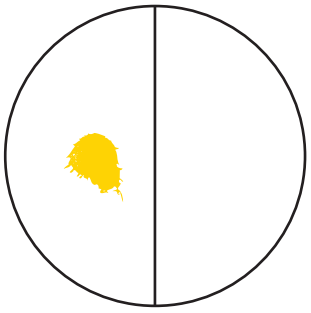

1/2

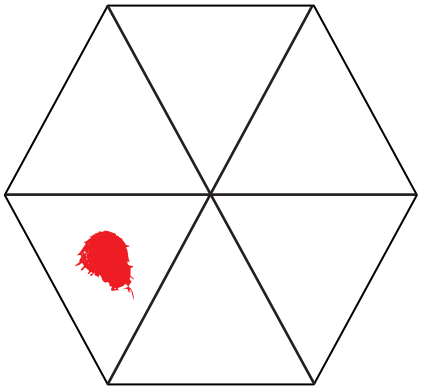

1/6

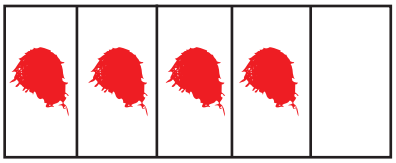

4/5

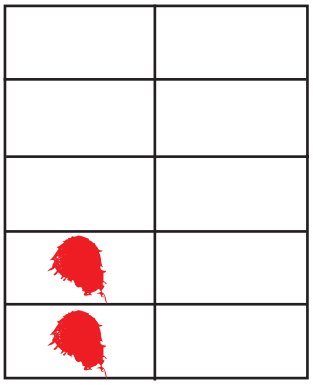

2/10

Male so an, dass die Rechnung stimmt!

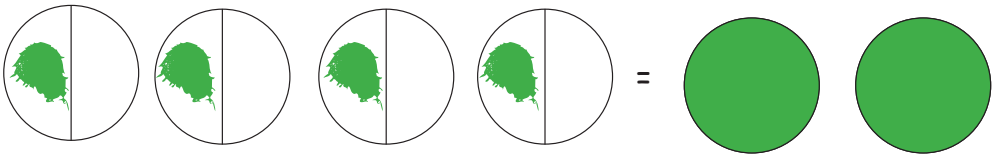

4/2 = 2 Ganze

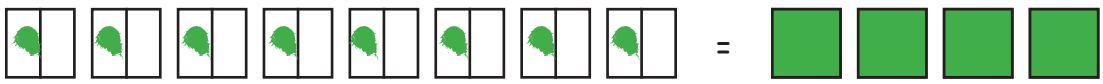

8/2 = 4 Ganze

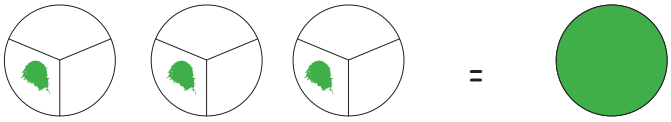

3/3 = 1 Ganzes

JI © Aduis